Time: 10 Minutes	Paper Math 7 (T-1)	Total Marks: 10

4th Month, 2nd Week, 4th Day	Exercise 3.5 Q # (4,5,6)

☆ **Answer the following questions:** درج ذیل سوالات کے جواب دیں۔

Q.1.

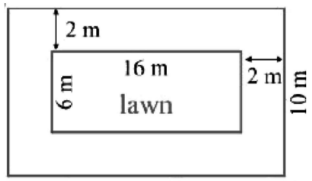

Find the area of walking track around the lawn. **(1x5=5)**

صحن کے اردگرد پیدل چلنے کے راستے کا رقبہ معلوم کریں۔

Q.2.

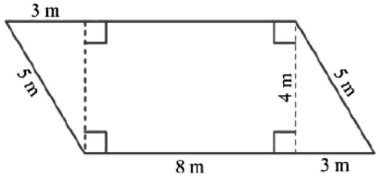

Find the perimeter and area of the given figure. **(1x5=5)**

دی گئی شکل کا احاطہ اور رقبہ معلوم کریں۔

Time: 10 Minutes	Paper Math 7 (T-1)	Total Marks: 10

4th Month, 2nd Week, 4th Day	Exercise 3.5 Q # (4,5,6)

☆ **Answer the following questions:** درج ذیل سوالات کے جواب دیں۔

Q.1.

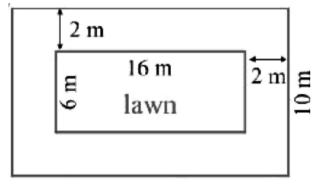

Find the area of walking track around the lawn. **(1x5=5)**

صحن کے اردگرد پیدل چلنے کے راستے کا رقبہ معلوم کریں۔

Q.2.

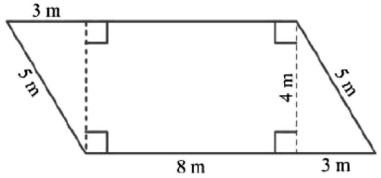

Find the perimeter and area of the given figure. **(1x5=5)**

دی گئی شکل کا احاطہ اور رقبہ معلوم کریں۔

Time: 10 Minutes	Paper Math 7 (T-1)	Total Marks: 10

4th Month, 2nd Week, 4th Day	Exercise 3.5 Q # (4,5,6)

☆ **Answer the following questions:** درج ذیل سوالات کے جواب دیں۔

Q.1.

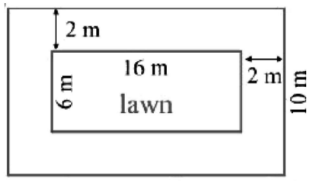

Find the area of walking track around the lawn. **(1x5=5)**

صحن کے اردگرد پیدل چلنے کے راستے کا رقبہ معلوم کریں۔

Q.2.

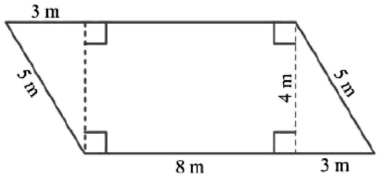

Find the perimeter and area of the given figure. **(1x5=5)**

دی گئی شکل کا احاطہ اور رقبہ معلوم کریں۔

Time: 10 Minutes	Paper Math 7 (T-1)	Total Marks: 10

4th Month, 2nd Week, 4th Day	Exercise 3.5 Q # (4,5,6)

☆ **Answer the following questions:** درج ذیل سوالات کے جواب دیں۔

Q.1.

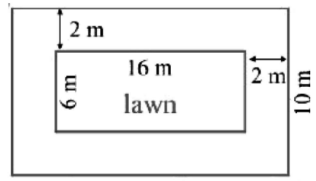

Find the area of walking track around the lawn. **(1x5=5)**

صحن کے اردگرد پیدل چلنے کے راستے کا رقبہ معلوم کریں۔

Q.2.

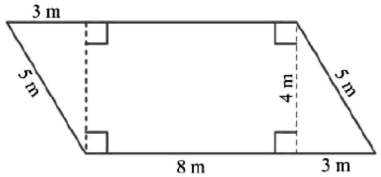

Find the perimeter and area of the given figure. **(1x5=5)**

دی گئی شکل کا احاطہ اور رقبہ معلوم کریں۔